MEASURE AND COMPARE

Weight

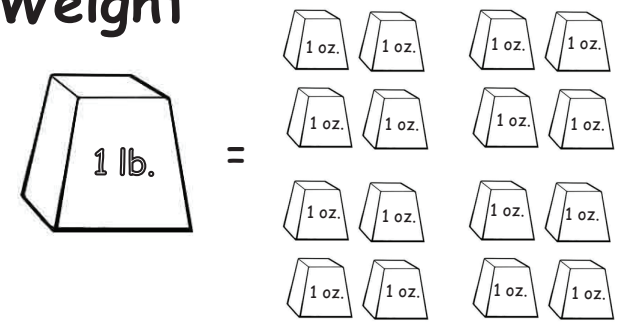

1 pound = 16 ounces

Volume

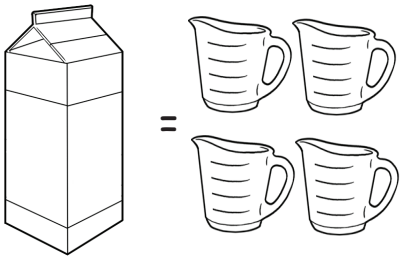

1 quart = 4 cups

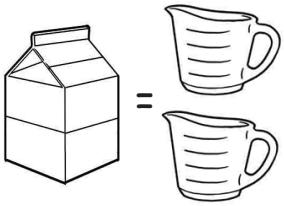

1 pint = 2 cups

8 ounces of grapes weigh

A. 1 pound

B. 1/2 pound

C. 2 pounds

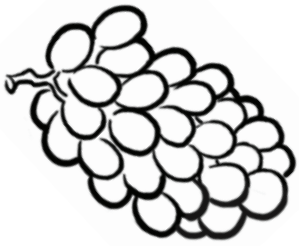

How many pints are in **1 quart** of juice?

A. 2 pints

B. 3 pints

C. 4 pints

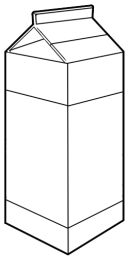

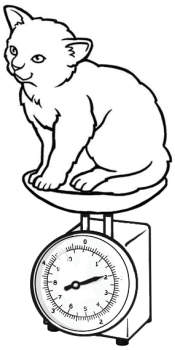

The kitten weighs **2 pounds**. How many ounces does it weigh?

_____ ounces

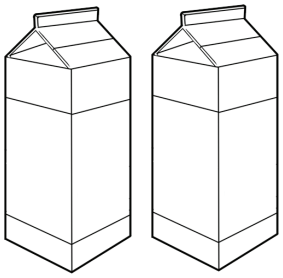

How many cups are in **2 quarts** of milk?

A. 6 cups

B. 10 cups

C. 8 cups

Which weighs more?

A. 12 ounces of oranges

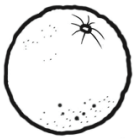

B. 2 pounds of apples

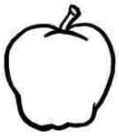

True or False

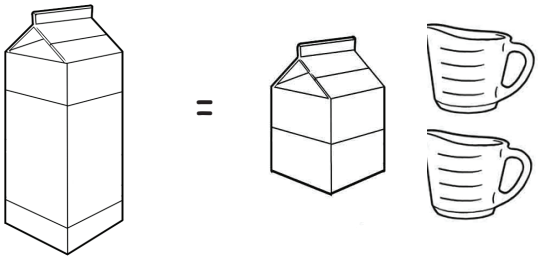

education.com Copyright © 2012-2013 by Education.com